Two Step Function Machines

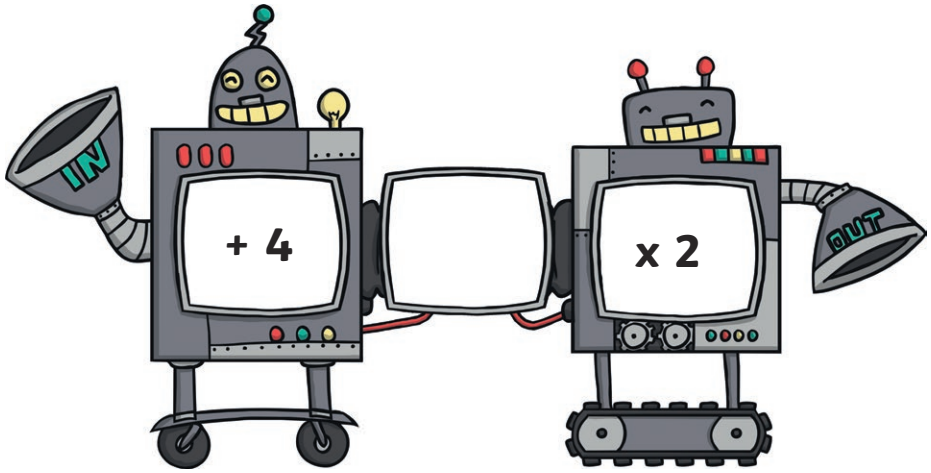

1)	5		
2)	9		
3)	4		
4)	16		
5)	12		

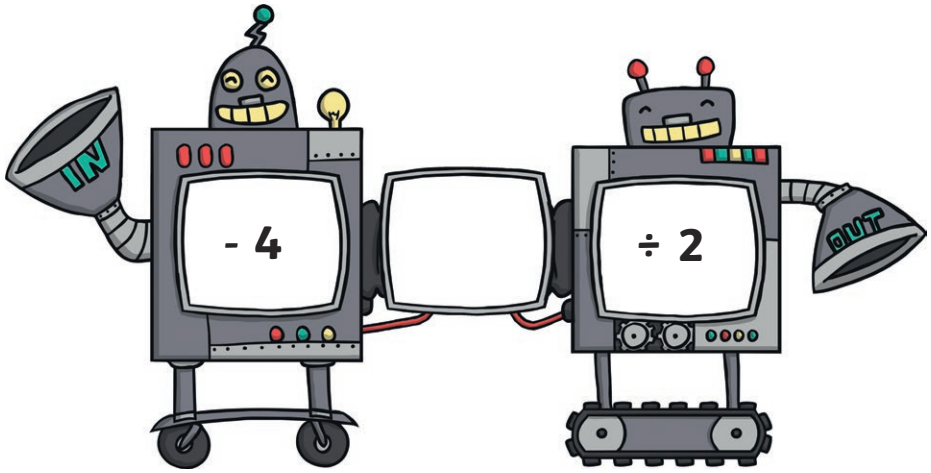

6)	14		
7)	20		
8)	54		
9)	34		
10)	28		

Two Step Function Machines

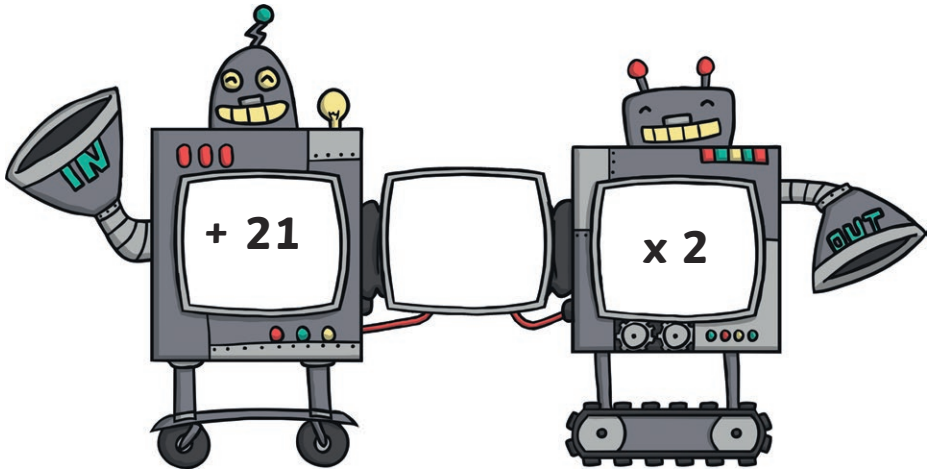

11)	7	→		
12)	13	→		
13)	22	→		
14)	19	→		
15)	27	→		

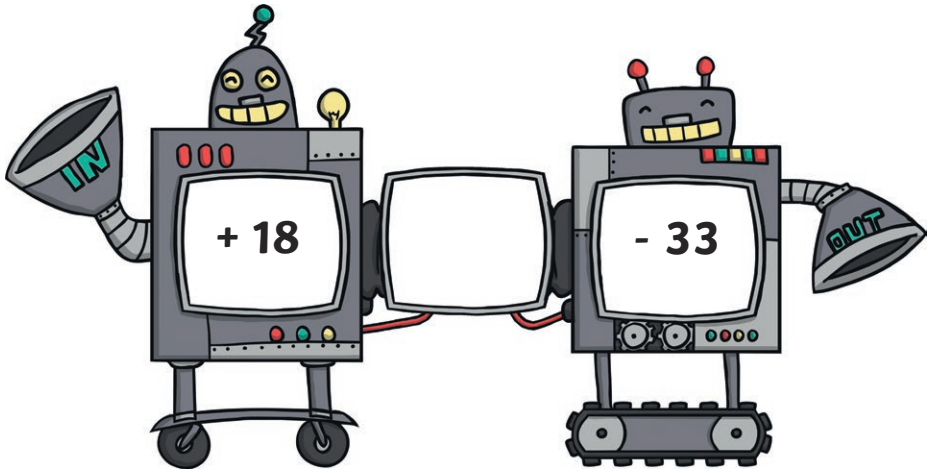

16)	50	→		
17)	67	→		
18)	72	→		
19)	56	→		
20)	91	→		

Two Step Function Machines Answers

1. 18
2. 26
3. 16
4. 40
5. 32
6. 5
7. 8
8. 25
9. 15
10. 12
11. 56
12. 68
13. 86
14. 80
15. 96
16. 35
17. 52
18. 57
19. 41
20. 76